Name_____ Period _____

Digestive System

Use the information from pages 376-379 in your textbook to fill in the table.

Structure/Substance		Picture	Function
***Mouth**	*Teeth	X	
	*Tongue	X	
	*Salivary glands	X	
	Saliva	X	
	Amylase	X	
***Pharynx (throat)**	*Epiglottis	X	
	*Esophagus	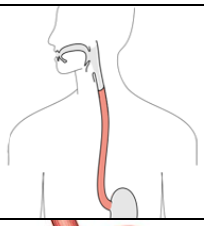	
***Stomach**	Stomach	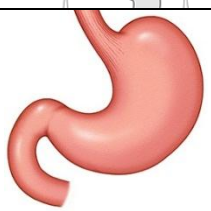	
	Hydrochloric acid	X	
	Pepsin	X	
***Small intestine**	Small intestine	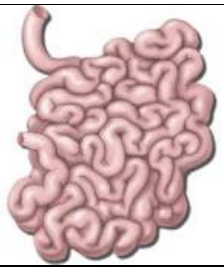	
	Villi	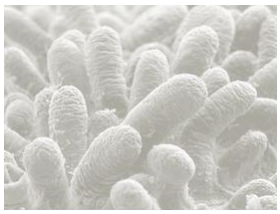	
***Liver**		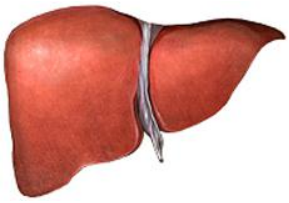	

Name_____ Period _____

***Pancreas**	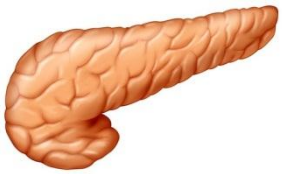	
***Large intestine (colon)**	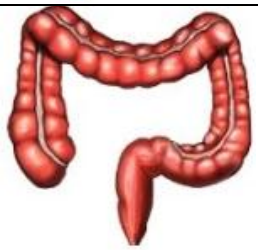	
***Rectum**	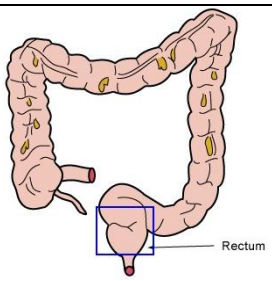	

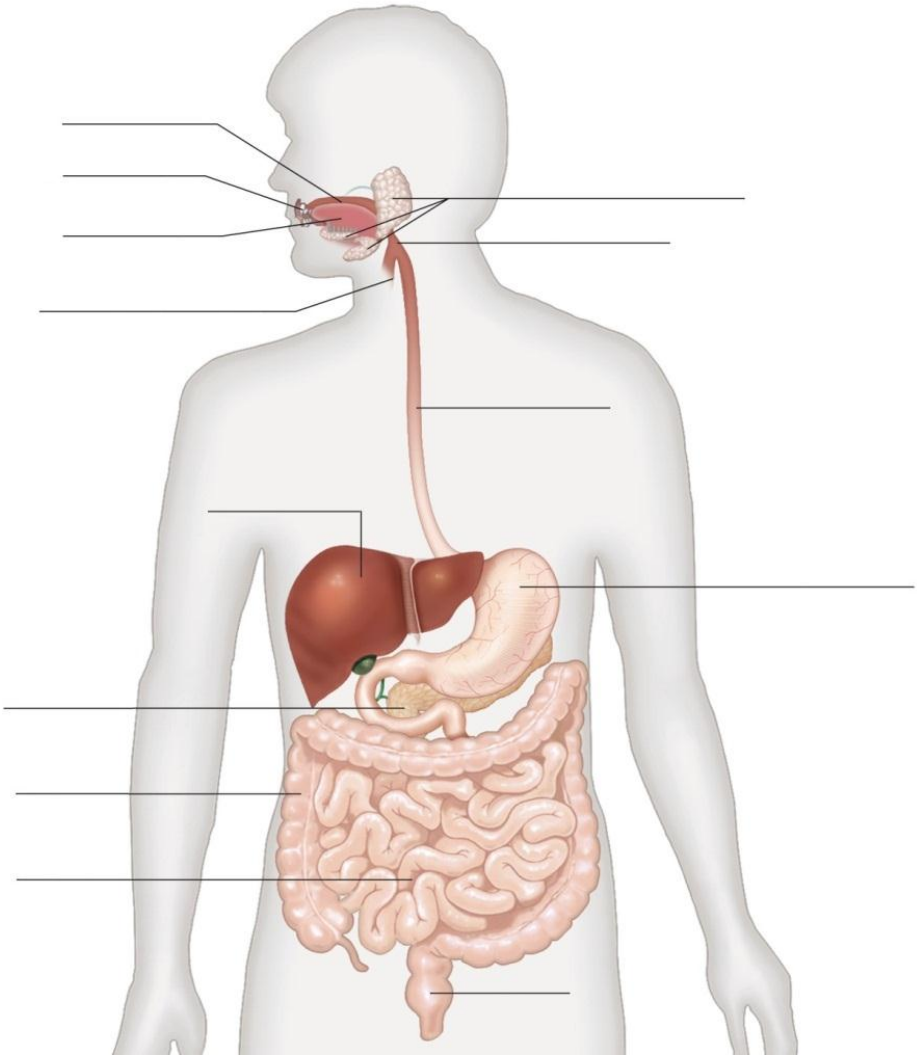

Label the parts of the digestive system with the *structures from the table.